Comparing and Ordering Fractions

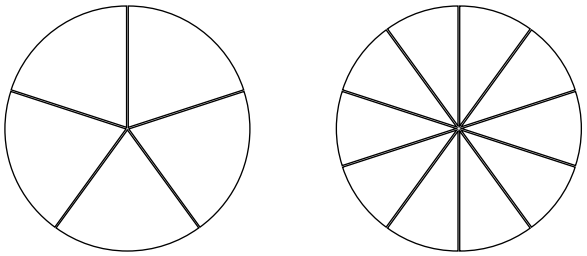

$\frac{2}{5}$ ☐ $\frac{6}{10}$

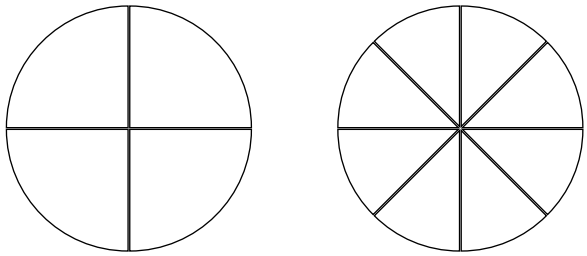

$\frac{3}{4}$ ☐ $\frac{6}{8}$

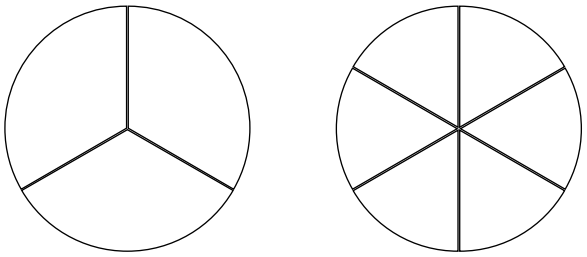

$\frac{2}{3}$ ☐ $\frac{3}{6}$

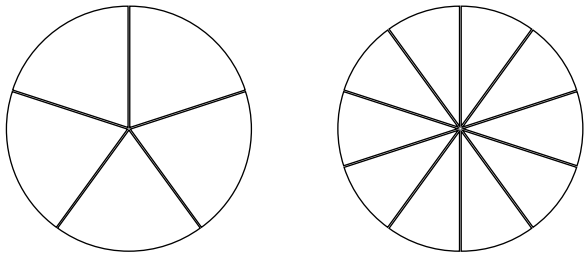

$\frac{3}{5}$ ☐ $\frac{4}{10}$

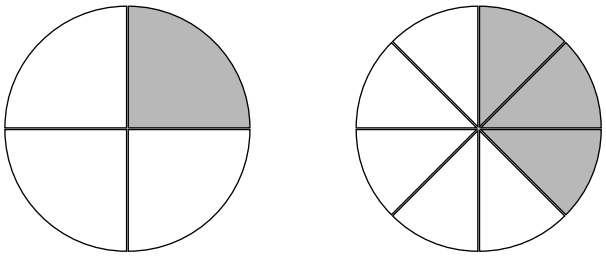

$\frac{\square}{\square}$ ☐ $\frac{\square}{\square}$

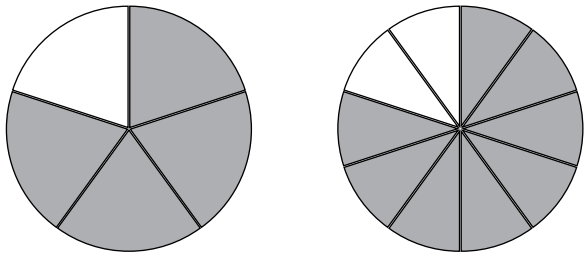

$\frac{\square}{\square}$ ☐ $\frac{\square}{\square}$

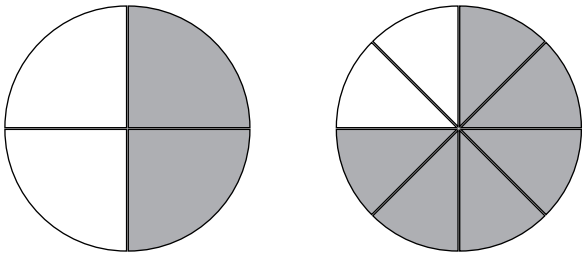

$\frac{\square}{\square}$ ☐ $\frac{\square}{\square}$

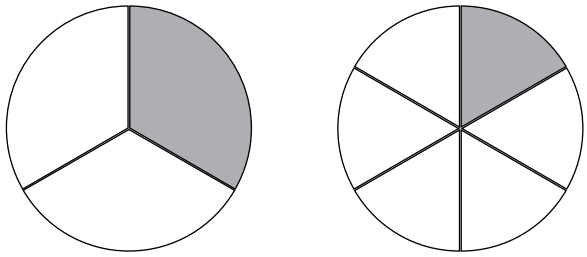

$\frac{\square}{\square}$ ☐ $\frac{\square}{\square}$

Colour in the circles to represent each fraction and then put each fraction in order from smallest to largest.

$\frac{3}{4}$

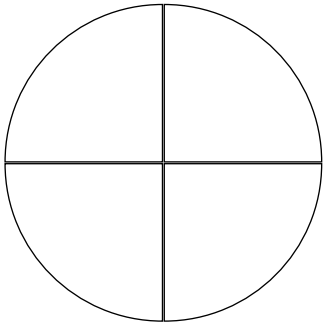

$\frac{2}{8}$

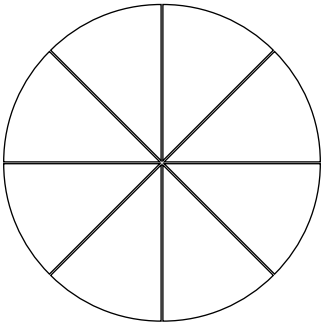

$\frac{2}{4}$

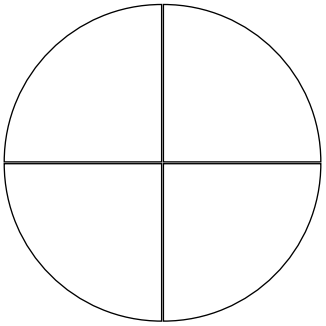

$\frac{5}{8}$

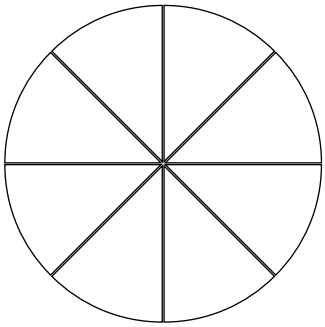

$\frac{7}{8}$

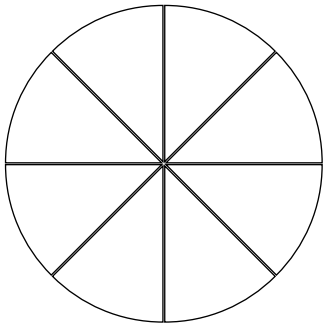

$\frac{\square}{\square}$ $\frac{\square}{\square}$ $\frac{\square}{\square}$ $\frac{\square}{\square}$ $\frac{\square}{\square}$

Smallest **Largest**

Comparing and Ordering Fractions

Answers

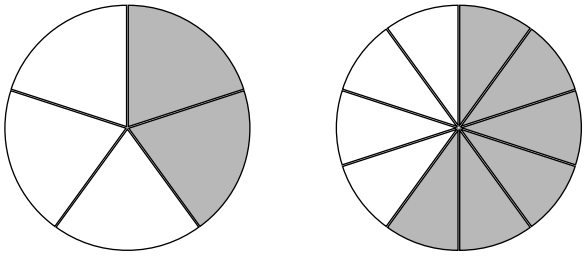

$\frac{2}{5}$ **<** $\frac{6}{10}$

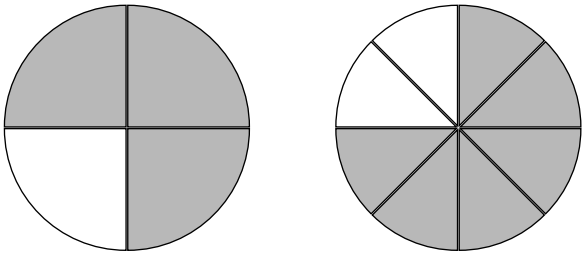

$\frac{3}{4}$ **=** $\frac{6}{8}$

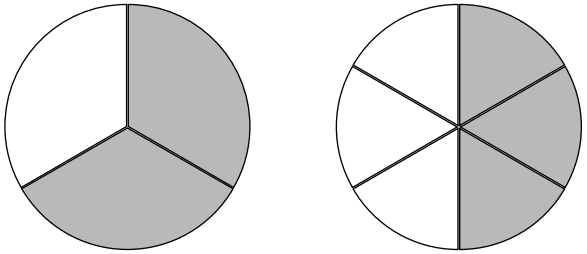

$\frac{2}{3}$ **>** $\frac{3}{6}$

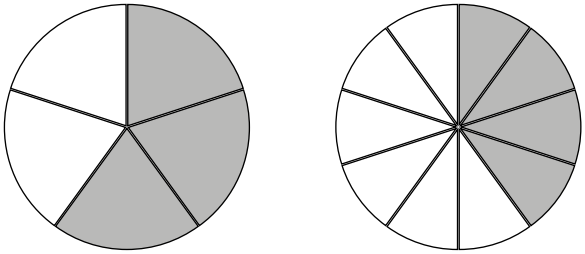

$\frac{3}{5}$ **>** $\frac{4}{10}$

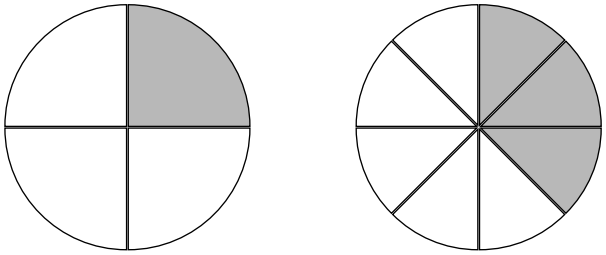

$\frac{1}{4}$ **<** $\frac{3}{8}$

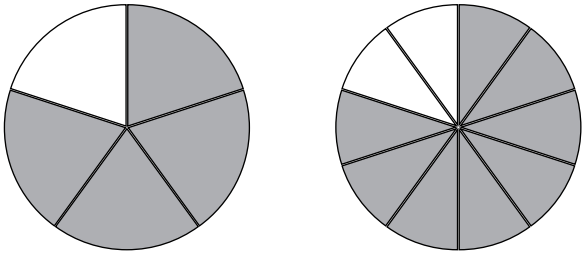

$\frac{4}{5}$ **=** $\frac{8}{10}$

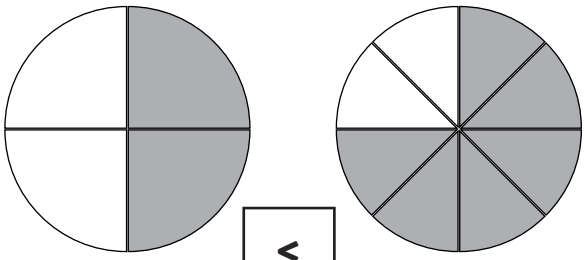

$\frac{2}{4}$ **<** $\frac{6}{8}$

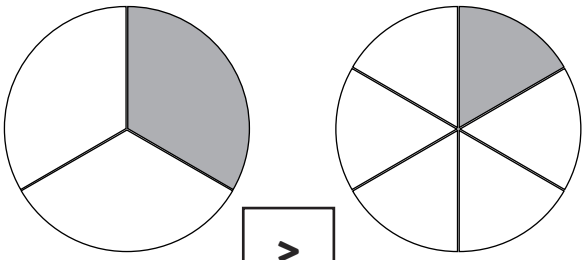

$\frac{1}{3}$ **>** $\frac{1}{6}$

Colour in the circles to represent each fraction and then put each fraction in order from smallest to largest.

$\frac{3}{4}$

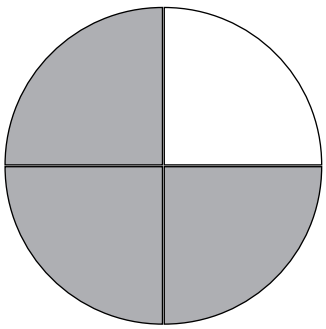

$\frac{2}{8}$

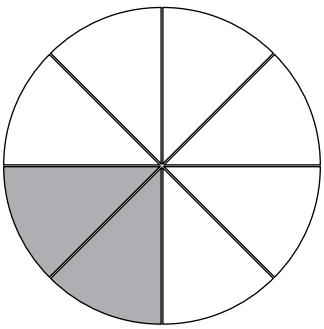

$\frac{2}{4}$

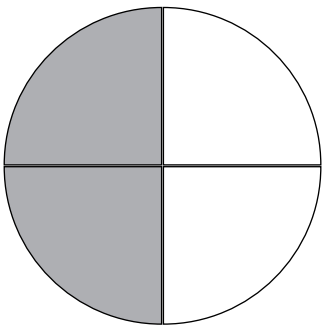

$\frac{5}{8}$

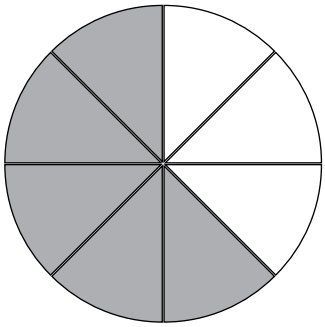

$\frac{7}{8}$

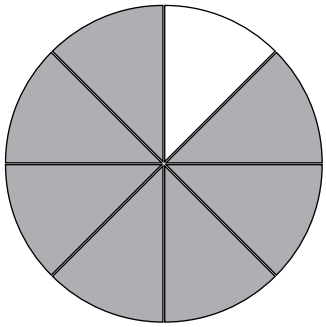

$\frac{2}{8}$ $\frac{2}{4}$ $\frac{5}{8}$ $\frac{3}{4}$ $\frac{7}{8}$

Smallest **Largest**

Comparing and Ordering Fractions

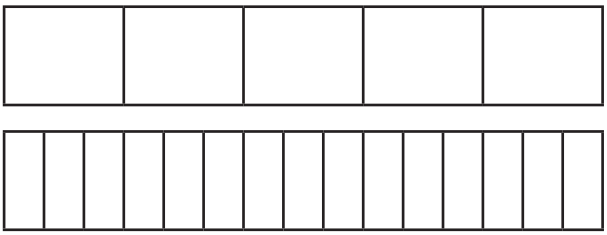

$\frac{2}{5}$ ☐ $\frac{6}{15}$

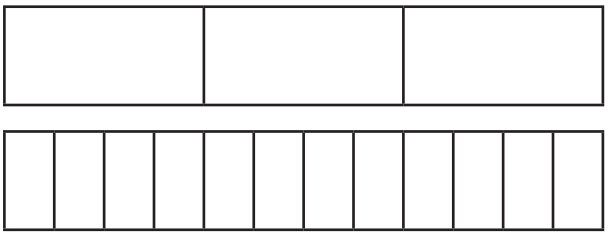

$\frac{2}{3}$ ☐ $\frac{10}{12}$

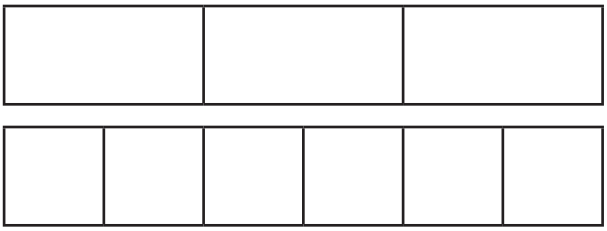

$\frac{2}{3}$ ☐ $\frac{3}{6}$

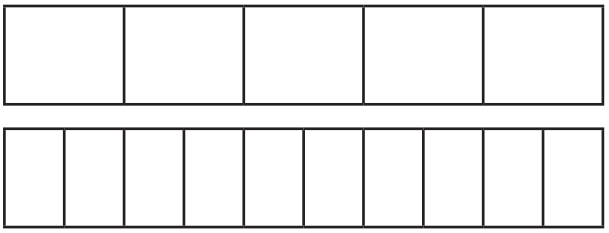

$\frac{3}{5}$ ☐ $\frac{4}{10}$

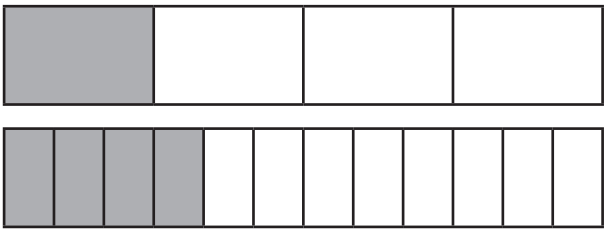

$\frac{☐}{☐}$ ☐ $\frac{☐}{☐}$

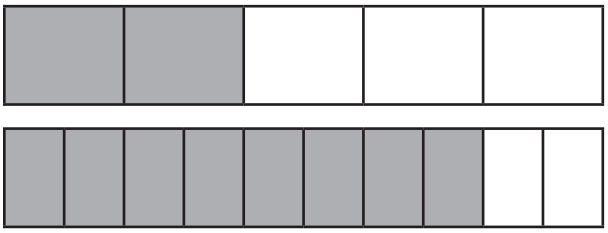

$\frac{☐}{☐}$ ☐ $\frac{☐}{☐}$

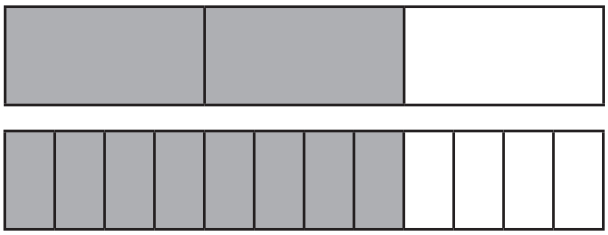

$\frac{☐}{☐}$ ☐ $\frac{☐}{☐}$

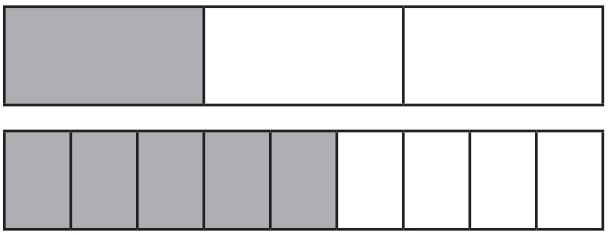

$\frac{☐}{☐}$ ☐ $\frac{☐}{☐}$

Colour in the circles to represent each fraction and then put each fraction in order from smallest to largest.

$\frac{1}{3}$

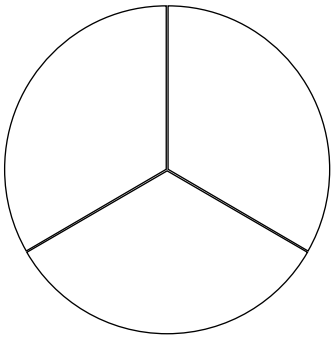

$\frac{4}{6}$

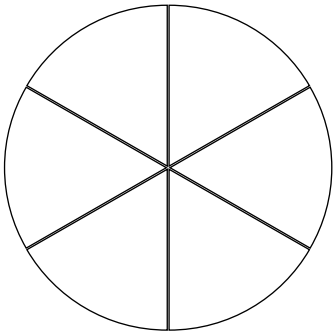

$\frac{3}{12}$

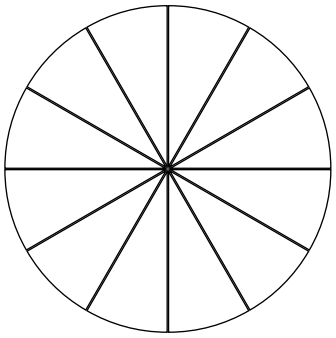

$\frac{3}{6}$

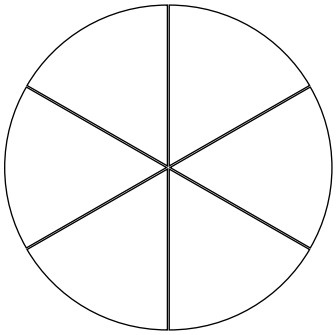

$\frac{5}{6}$

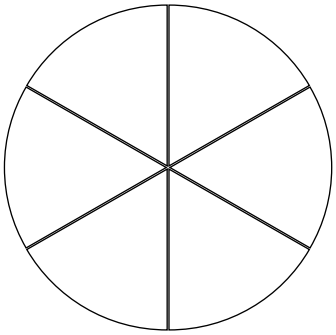

$\frac{\square}{\square}$ $\frac{\square}{\square}$ $\frac{\square}{\square}$ $\frac{\square}{\square}$ $\frac{\square}{\square}$

Smallest **Largest**

Comparing and Ordering Fractions

Answers

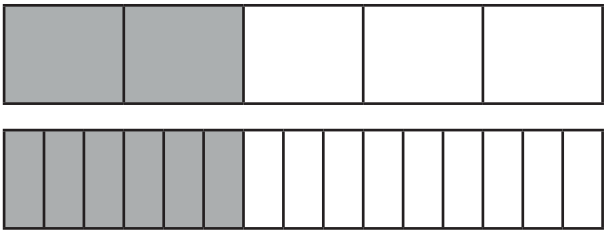

$\frac{2}{5}$ = $\frac{6}{15}$

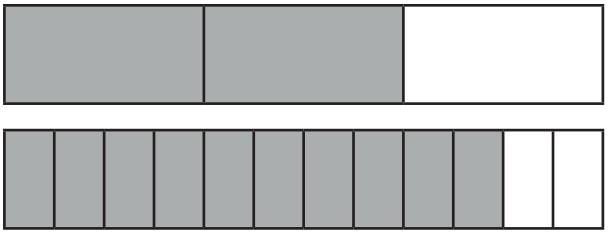

$\frac{2}{3}$ < $\frac{10}{12}$

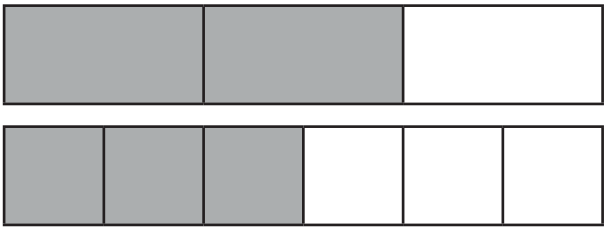

$\frac{2}{3}$ > $\frac{3}{6}$

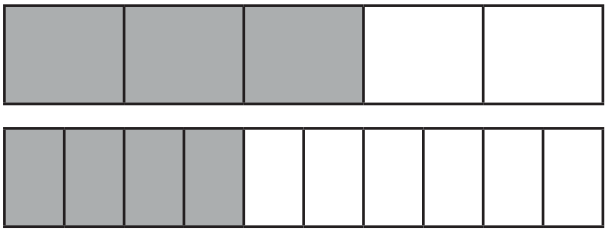

$\frac{3}{5}$ > $\frac{4}{10}$

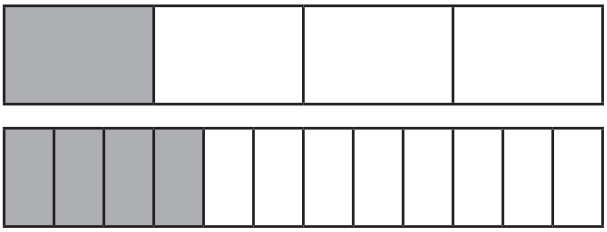

$\frac{1}{4}$ < $\frac{4}{12}$

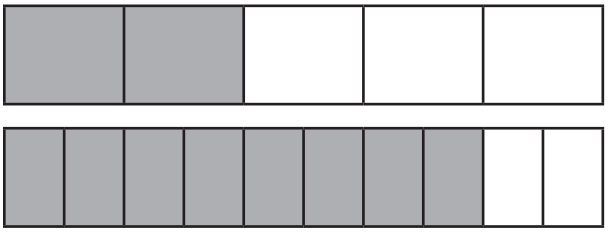

$\frac{2}{5}$ < $\frac{8}{10}$

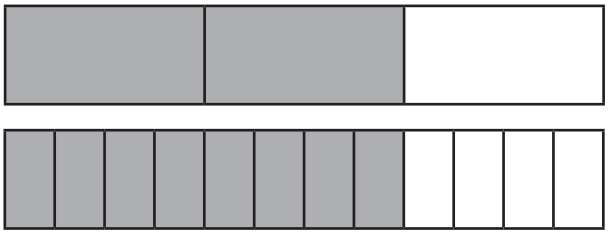

$\frac{2}{3}$ = $\frac{8}{12}$

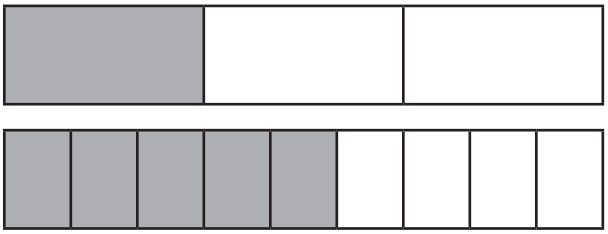

$\frac{1}{3}$ < $\frac{5}{9}$

Colour in the circles to represent each fraction and then put each fraction in order from smallest to largest.

$\frac{1}{3}$

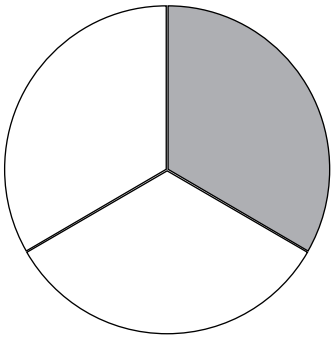

$\frac{4}{6}$

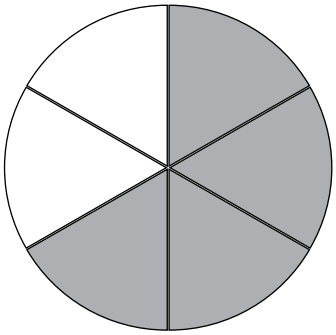

$\frac{3}{12}$

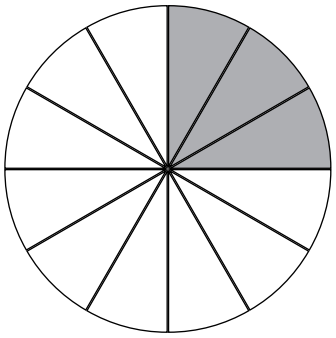

$\frac{3}{6}$

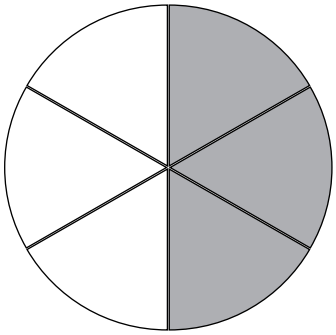

$\frac{5}{6}$

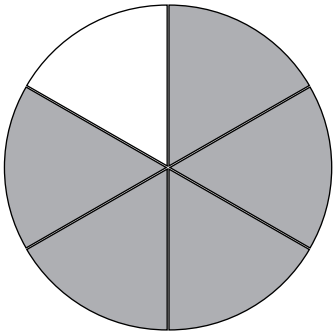

$\frac{3}{12}$ $\frac{1}{3}$ $\frac{3}{6}$ $\frac{4}{6}$ $\frac{5}{6}$

Smallest **Largest**

Comparing and Ordering Fractions

Use the symbols <, = or > to complete the following:

$\frac{3}{5}$ ☐ $\frac{12}{15}$ $\frac{2}{8}$ ☐ $\frac{4}{16}$

$\frac{2}{3}$ ☐ $\frac{4}{9}$ $\frac{2}{7}$ ☐ $\frac{14}{21}$

$\frac{1}{4}$ ☐ $\frac{4}{16}$ $\frac{2}{5}$ ☐ $\frac{6}{20}$

Draw lines to match the fractions with their equivalent partners:

$\frac{2}{6}$	$\frac{16}{20}$
$\frac{3}{8}$	$\frac{5}{15}$
$\frac{4}{5}$	$\frac{6}{18}$
$\frac{2}{3}$	$\frac{10}{15}$
$\frac{1}{3}$	$\frac{9}{24}$

Order these fractions from smallest to largest:

$\frac{2}{5}$ $\frac{6}{10}$ $\frac{4}{5}$ $\frac{1}{5}$ $\frac{10}{20}$

_____

$\frac{2}{4}$ $\frac{9}{16}$ $\frac{5}{8}$ $\frac{1}{4}$ $\frac{3}{8}$

_____

Comparing and Ordering Fractions
Answers

$\frac{3}{5}$ $\boxed{<}$ $\frac{12}{15}$ $\qquad$ $\frac{2}{8}$ $\boxed{=}$ $\frac{4}{16}$

$\frac{2}{3}$ $\boxed{>}$ $\frac{4}{9}$ $\qquad$ $\frac{2}{7}$ $\boxed{<}$ $\frac{14}{21}$

$\frac{1}{4}$ $\boxed{=}$ $\frac{4}{16}$ $\qquad$ $\frac{2}{5}$ $\boxed{>}$ $\frac{6}{20}$

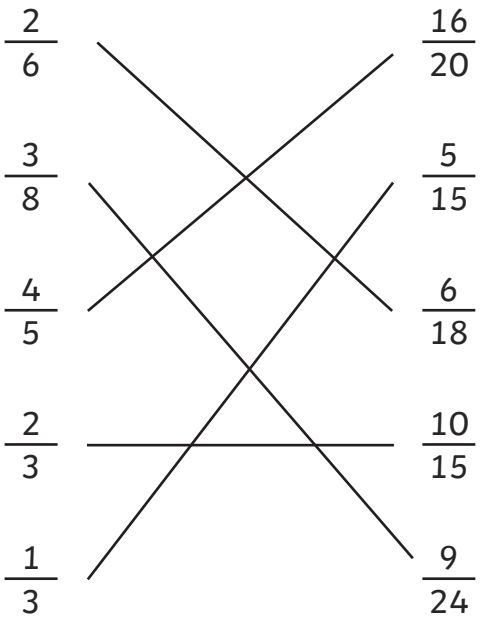

Draw lines to match the fractions with their equivalent partners:

Order these fractions from smallest to largest:

$\frac{2}{5}$ $\quad$ $\frac{6}{10}$ $\quad$ $\frac{4}{5}$ $\quad$ $\frac{1}{5}$ $\quad$ $\frac{10}{20}$

$\mathbf{\frac{1}{5}}$ $\quad$ $\mathbf{\frac{2}{5}}$ $\quad$ $\mathbf{\frac{10}{20}}$ $\quad$ $\mathbf{\frac{6}{10}}$ $\quad$ $\mathbf{\frac{4}{5}}$

$\frac{2}{4}$ $\quad$ $\frac{9}{16}$ $\quad$ $\frac{5}{8}$ $\quad$ $\frac{1}{4}$ $\quad$ $\frac{3}{8}$

$\mathbf{\frac{1}{4}}$ $\quad$ $\mathbf{\frac{3}{8}}$ $\quad$ $\mathbf{\frac{2}{4}}$ $\quad$ $\mathbf{\frac{9}{16}}$ $\quad$ $\mathbf{\frac{5}{8}}$